Exercises W 3: Reading E/R diagrams. Subclasses

1.

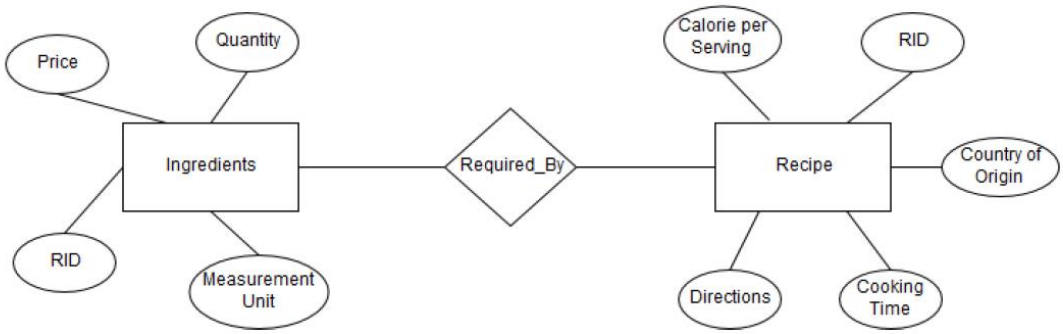

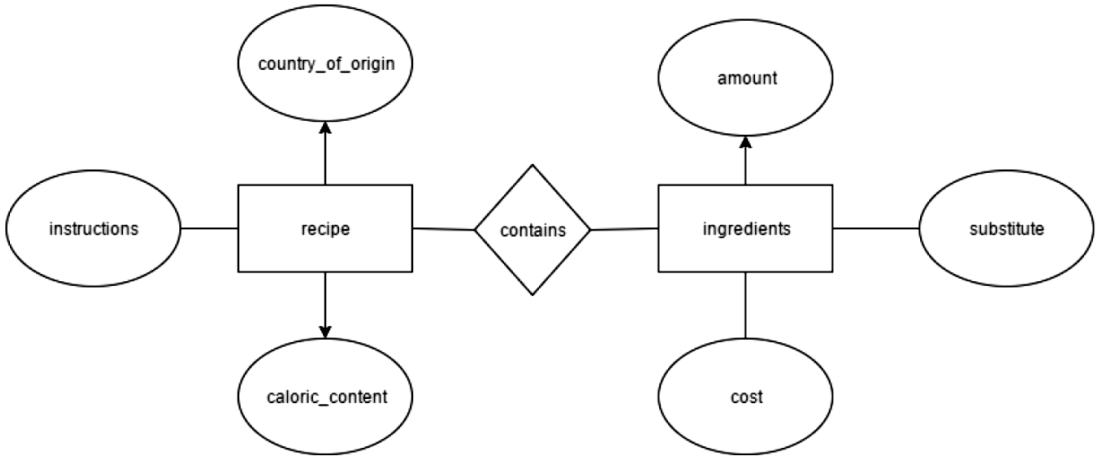

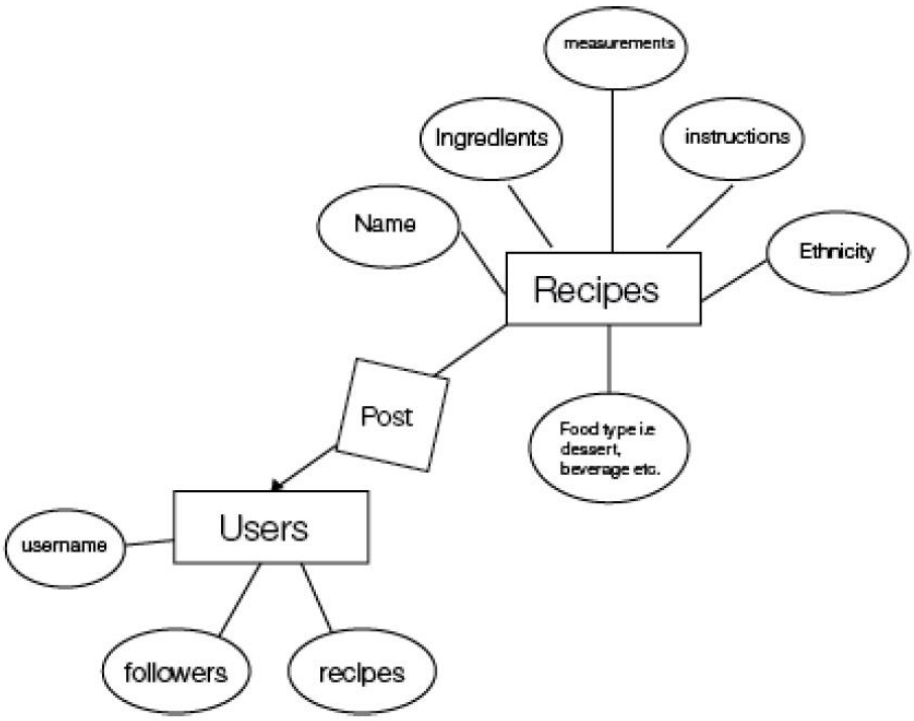

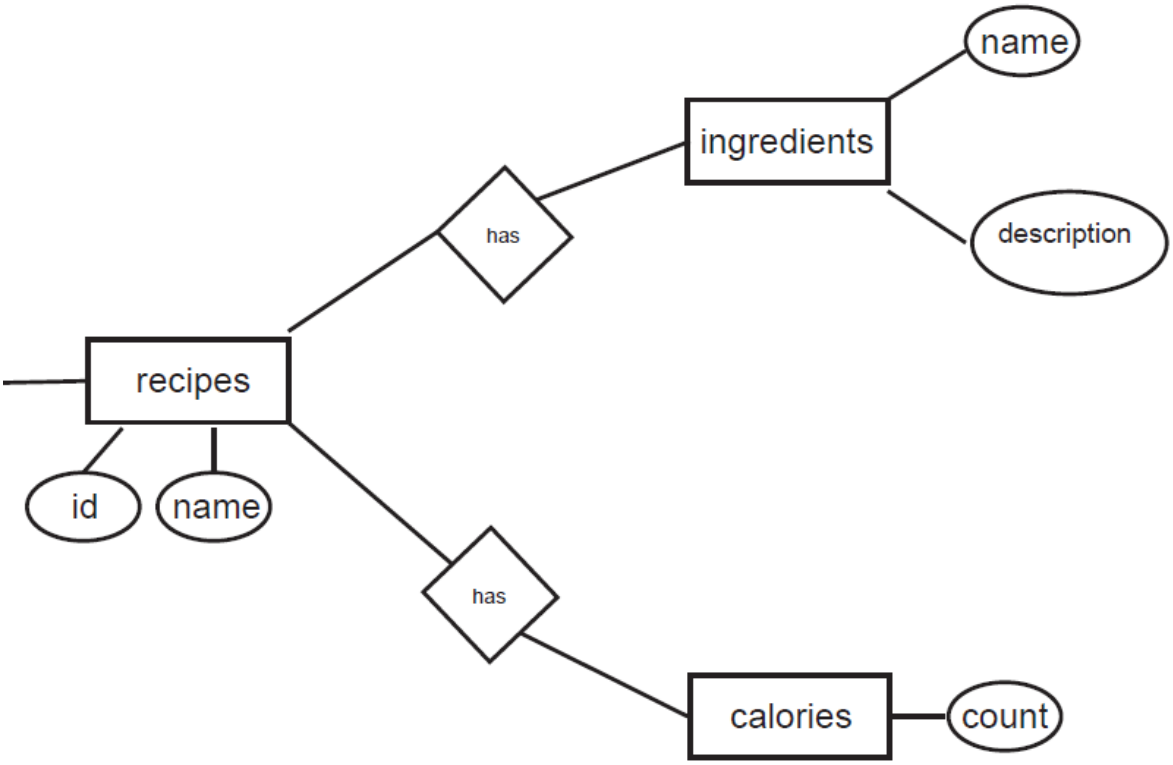

Identify problems in the following E/R diagrams for online recipe book

measurements
Ingredients
instructions
Name
Ethnicity
Recipes
Post
Food type i.e dessert, beverage etc.
Users
username
followers
recipes

name
ingredients
has
description
recipes
id
name
has
calories
count

2. Suppose we have two kinds of doctors: hospital doctors and family physicians. In addition to the SIN, name, specialty, and years of experience, we want to record the hospital name for the hospital doctors, and the office address for the family physicians. There can be doctors that are working in a hospital who are at the same time family physicians in their free time. Also there can be doctors for whom we don't know whether they are working in a hospital and/or whether they are family physicians or whether they are not working at all.

Convert the E/R diagram into relational schema using

a. Object-oriented approach

b. E/R approach

If we search for:

a) A family doctor with a given name
b) For all specialists by specialty
c) For all doctors with less than 1 year in the field

Which of the 2 approaches above is more efficient?

3.

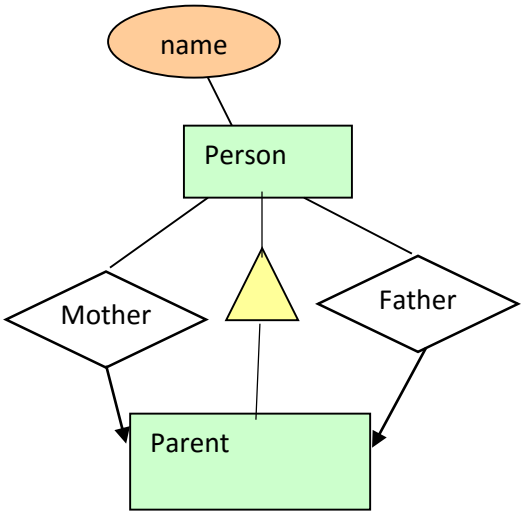

Convert E/R diagram for a simplified genealogy into schema, using all available approaches and discuss pro and contra of each approach.